Name _____ Class _____ Date _____

Practice 13-1

Exploring Periodic Data

Determine whether each function *is* or *is not* periodic. If it is, find the period.

1. 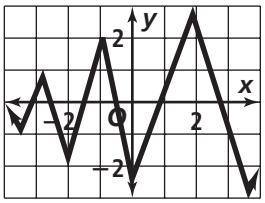

2. 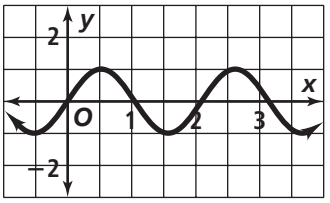

3. 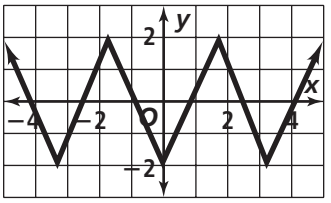

For each function, identify one cycle in two different ways. Then determine the period of the function.

4. 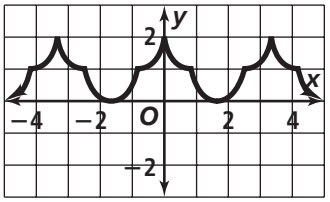

5. 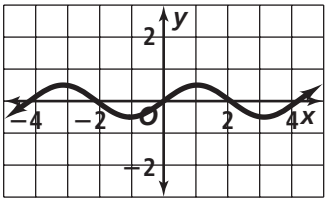

6. 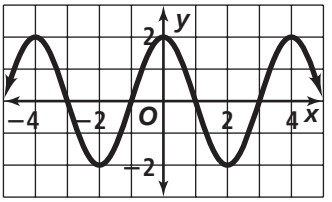

Find the period and amplitude of each periodic function.

7. 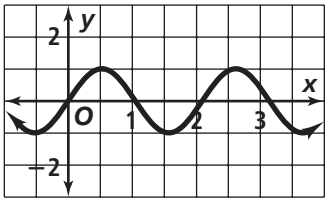

8. 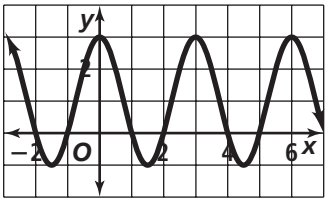

9. 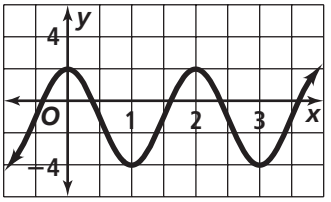

10. 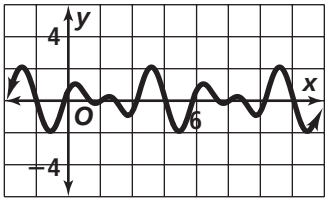

11. 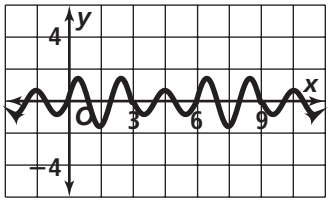

12. 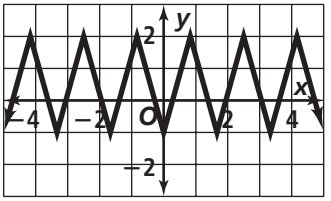

13. 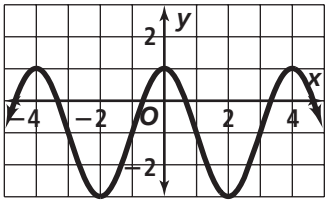

14. 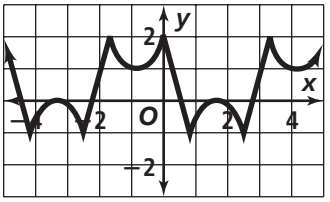

15. 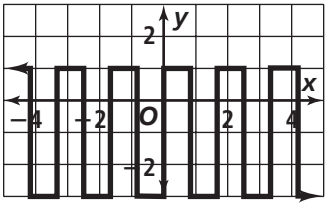

16. 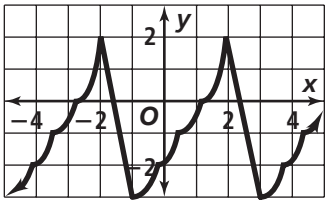

17. 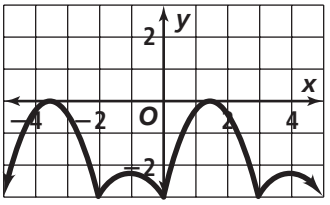

18. 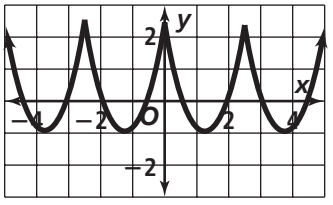

© Pearson Education, Inc., publishing as Pearson Prentice Hall. All rights reserved.