Name _____ Class _____ Date _____

Practice 4-4

Using Congruent Triangles: CPCTC

Explain how you can use SSS, SAS, ASA, or AAS with CPCTC to prove each statement true.

1.

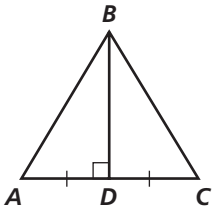

$\angle A \cong \angle C$

2.

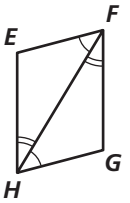

$\overline{HE} \cong \overline{FG}$

3.

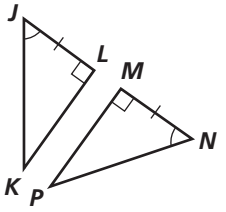

$\angle K \cong \angle P$

4.

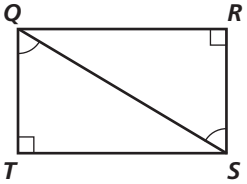

$\angle QST \cong \angle SQR$

5.

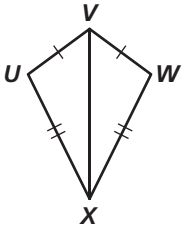

$\angle U \cong \angle W$

6.

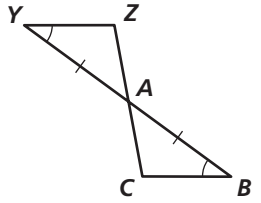

$\overline{ZA} \cong \overline{AC}$

7.

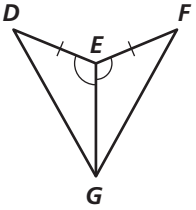

$\overline{FG} \cong \overline{DG}$

8.

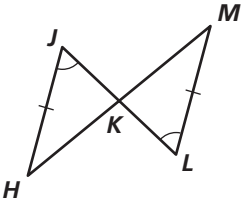

$\overline{JK} \cong \overline{KL}$

9.

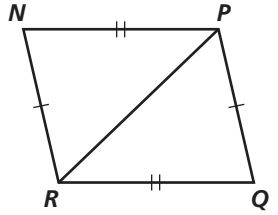

$\angle N \cong \angle Q$

Write a Plan for Proof.

10.

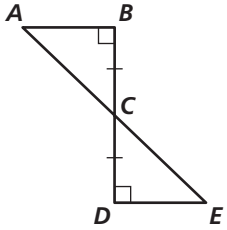

Given: $\overline{BD} \perp \overline{AB}$, $\overline{BD} \perp \overline{DE}$, $\overline{BC} \cong \overline{CD}$
Prove: $\angle A \cong \angle E$

11.

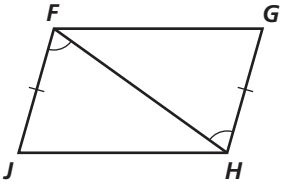

Given: $\overline{FJ} \cong \overline{GH}$, $\angle JFH \cong \angle GHF$
Prove: $\overline{FG} \cong \overline{JH}$

All rights reserved.

© Pearson Education, Inc., publishing as Pearson Prentice Hall.