Name:_____Date:_____Period:__

"Constructions" Practice **G.CO**

Use only a *Compass*, a *Straightedge,* and a *pencil* to perform each construction.

1)

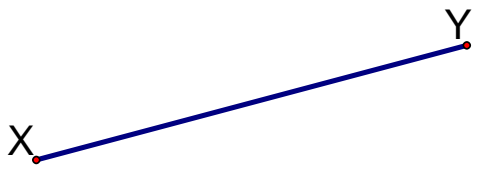

Use constructions to copy the segment shown

2)

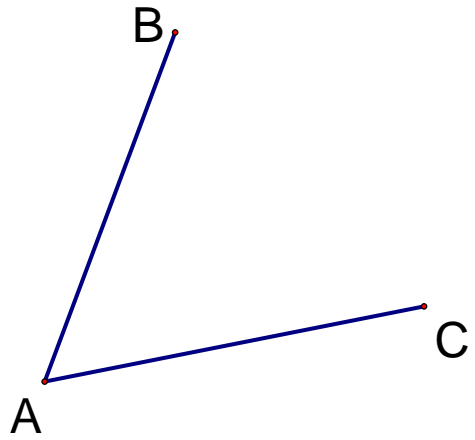

Use constructions to *copy* the angle shown.

3)

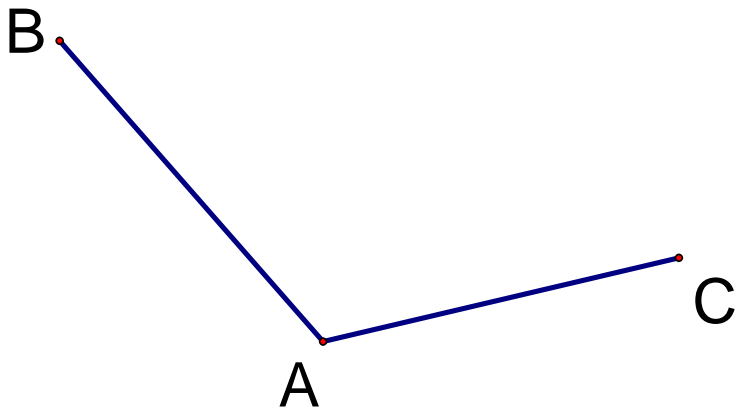

Use constructions to *bisect the angle* shown

4)

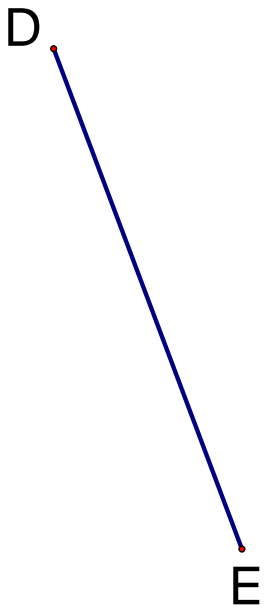

Use constructions to *bisect the segment* shown

5)

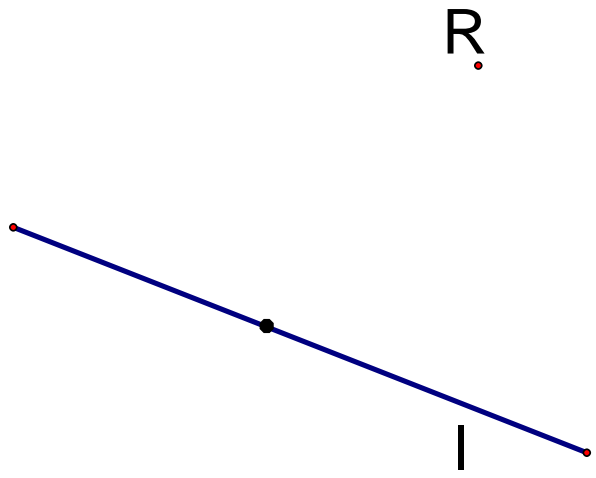

Use constructions to make a *parallel line through point* R

6)

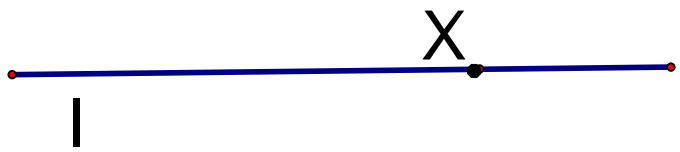

Construct a *perpendicular line through Point* X

7)

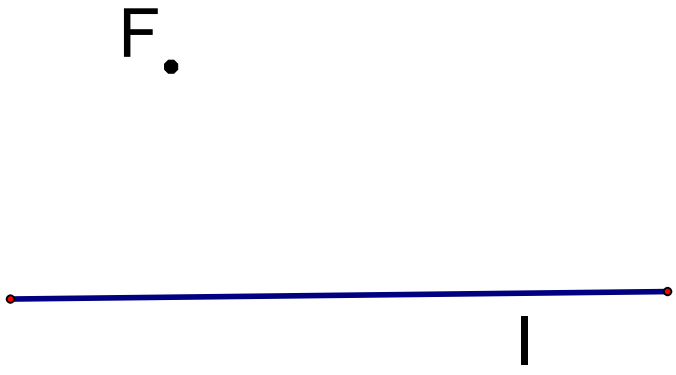

Construct a *perpendicular line through point not on the line* at F