Name _____ Class _____ Date _____

Practice 1-3

Points, Lines, and Planes

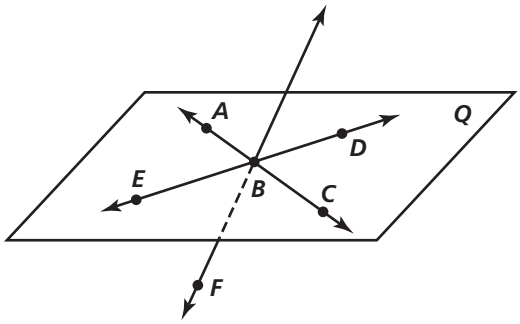

Refer to the diagram at the right for Exercises 1–15.

1. Name $\overleftrightarrow{AB}$ in another way.
2. Give two other names for plane Q.
3. Why is EBD not an acceptable name for plane Q?

Are the following sets of points collinear?

4. $\overleftrightarrow{AB}$ and C
5. B and F
6. $\overleftrightarrow{EB}$ and A
7. F and plane Q

Are the following sets of points coplanar?

8. E, B, and F
9. $\overleftrightarrow{DB}$ and $\overleftrightarrow{FC}$
10. $\overleftrightarrow{AC}$ and $\overleftrightarrow{ED}$
11. $\overleftrightarrow{AE}$ and $\overleftrightarrow{DC}$
12. F, A, B, and C
13. F, A, B, and D
14. plane Q and $\overleftrightarrow{EC}$
15. $\overleftrightarrow{FB}$ and $\overleftrightarrow{BD}$

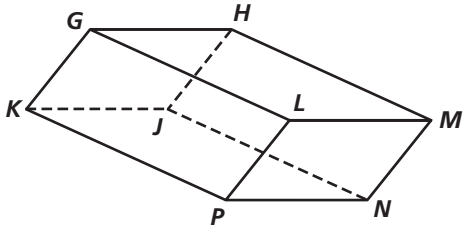

Find the intersection of the following lines and planes in the figure at the right.

16. $\overleftrightarrow{GK}$ and $\overleftrightarrow{LG}$
17. planes GLM and LPN
18. planes $GHPN$ and KJP
19. planes HJN and GKL
20. $\overleftrightarrow{KP}$ and plane KJN
21. $\overleftrightarrow{KM}$ and plane GHL

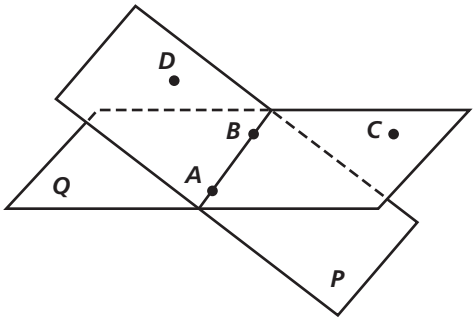

Refer to the diagram at the right.

22. Name plane P in another way.
23. Name plane Q in another way.
24. What is the intersection of planes P and Q?
25. Are A and C collinear?
26. Are D, A, B, and C coplanar?
27. Are D and C collinear?
28. What is the intersection of $\overleftrightarrow{AB}$ and $\overleftrightarrow{DC}$?
29. Are planes P and Q coplanar?
30. Are $\overleftrightarrow{AB}$ and plane Q coplanar?
31. Are B and C collinear?

© Pearson Education, Inc., publishing as Pearson Prentice Hall. All rights reserved.