Practice 8-4: Cosine Formula

Write the ratios for sin, cos, and tan of angle P.

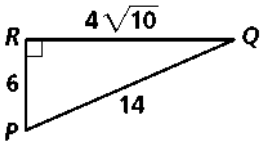

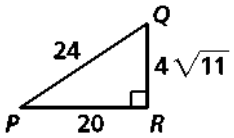

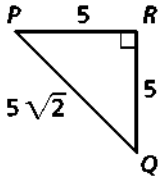

Find the value of *x*. Round answers to the nearest tenth.

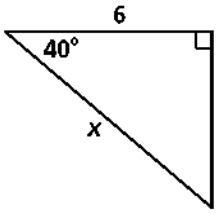

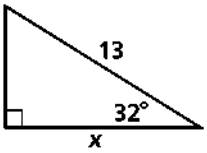

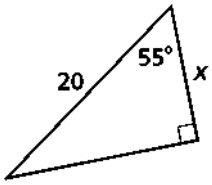

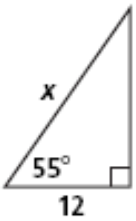

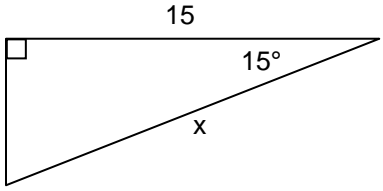

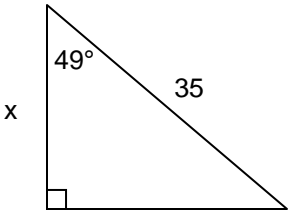

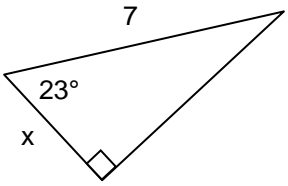

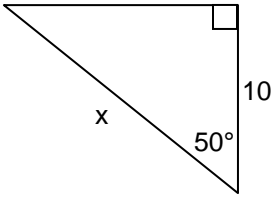

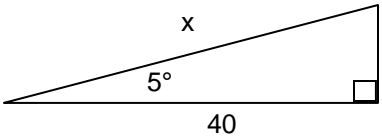